Cambridge Assessment International Education

Cambridge International AS & A Level

GEOGRAPHY **9696/03**

Paper 3 Advanced Physical Geography Options **For examination from 2020**

SPECIMEN INSERT **1 hour 30 minutes**

0123456789

INFORMATION

- This insert contains all the resources referred to in the questions.
- You may annotate this insert and use the blank spaces for planning. **Do not write your answers** on the insert.

This document has **6** pages. Blank pages are indicated.

© UCLES 2019

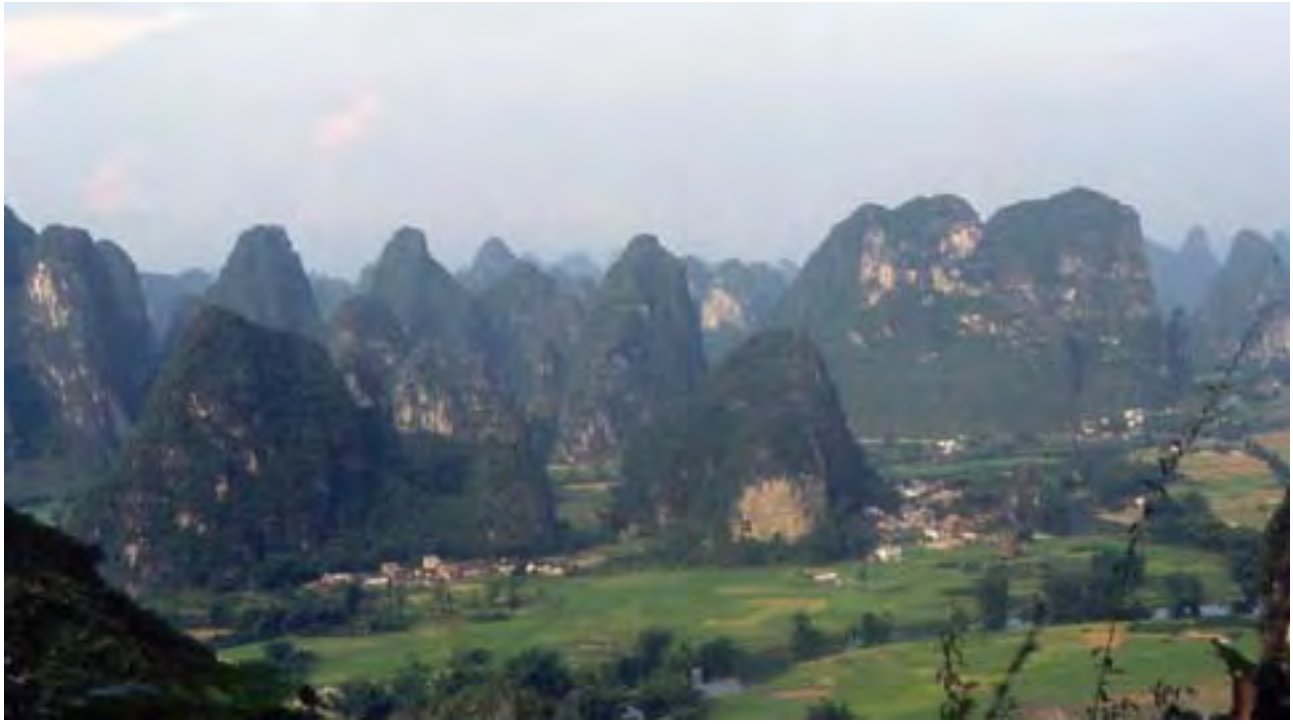

Fig. 1.1 for Question 1

A tropical limestone (tower karst) landscape

© UCLES 2019

Fig. 4 for Question 4

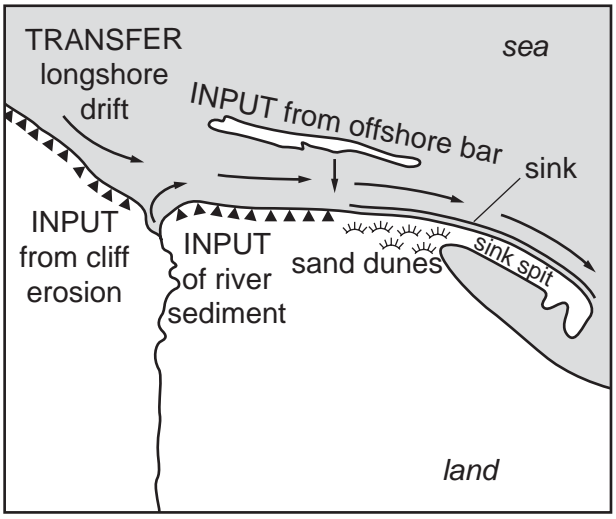

Fig. 4.1 undisturbed sediment cell

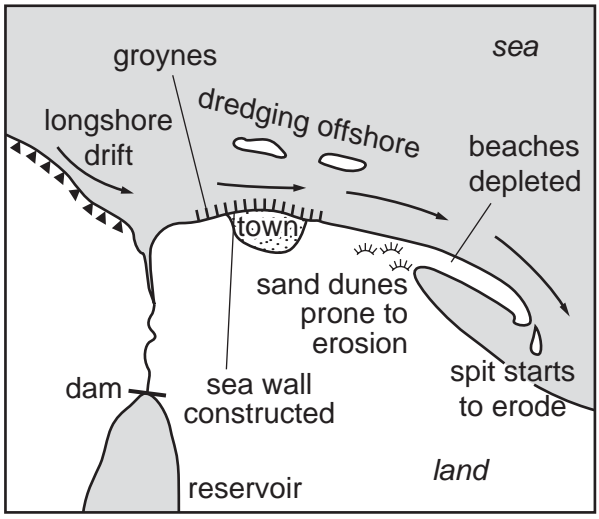

Fig. 4.2 sediment cell after disturbance

Key

▲▲▲▲ steep slope/cliffs

river

dunes

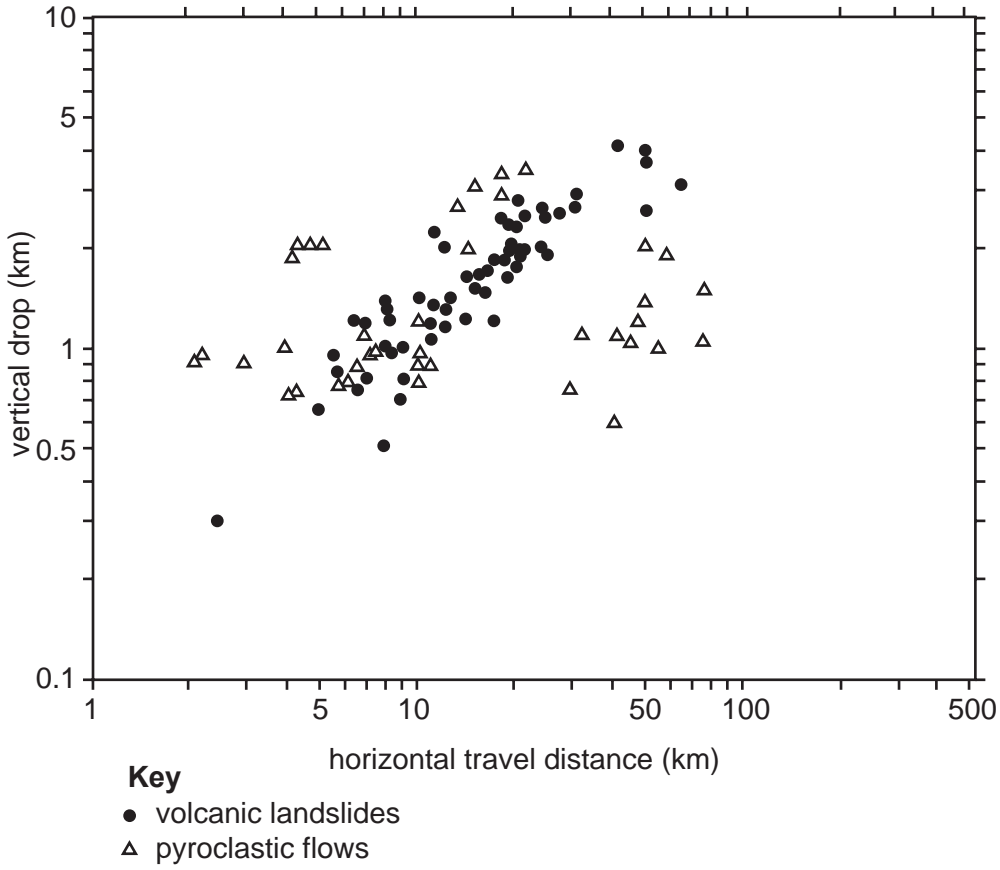

Fig. 7.1 for Question 7

Vertical drop and horizontal travel distance of two volcanic hazards

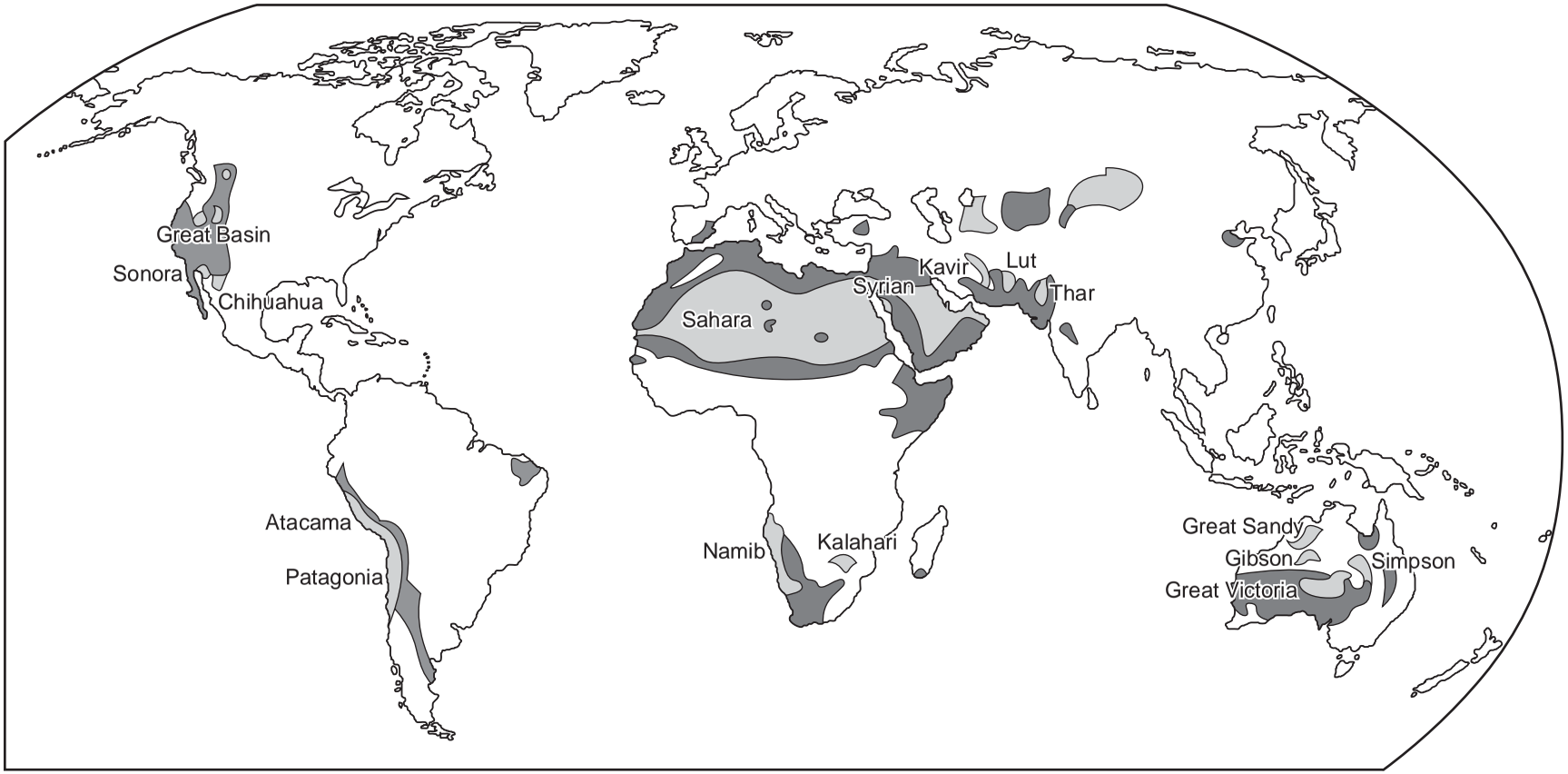

Fig. 10.1 for Question 10

Areas at high risk from desertification

Key

existing deserts

areas with high risk of desertification

© UCLES 2019

PMT

BLANK PAGE

Copyright Acknowledgements:

Question 1 © www.fotogeographic.de/thema_kaust/images/tk_moon1a.jpg; 6 April 2011.
Question 7 © A J Gerrard; Mountain Environments: *An Examination of the Physical Geography of Mountains*; The MIT Press; 1990.

Permission to reproduce items where third-party owned material protected by copyright is included has been sought and cleared where possible. Every reasonable effort has been made by the publisher (UCLES) to trace copyright holders, but if any items requiring clearance have unwittingly been included, the publisher will be pleased to make amends at the earliest possible opportunity.

Cambridge Assessment International Education is part of the Cambridge Assessment Group. Cambridge Assessment is the brand name of the University of Cambridge Local Examinations Syndicate (UCLES), which itself is a department of the University of Cambridge.

© UCLES 2019